NAME _____ DATE _____

OBSERVING THE OBJECTS

Solve. You may draw or cross off (X) by observing the objects.

1)

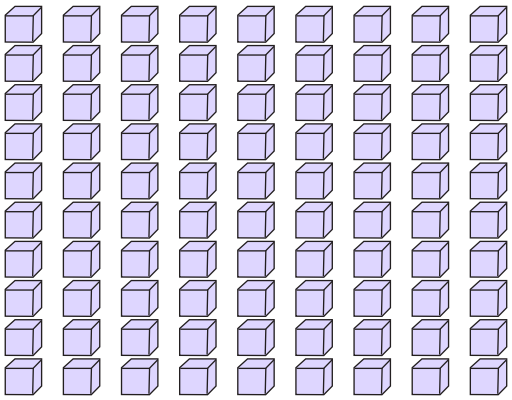

1 more than 90 is ___.

2)

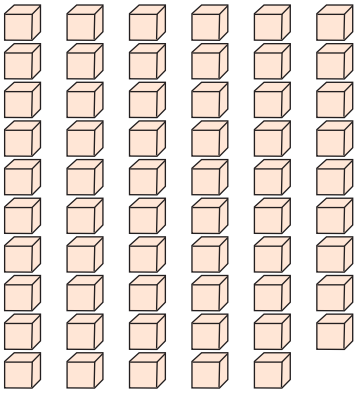

1 less than 59 is ___.

3)

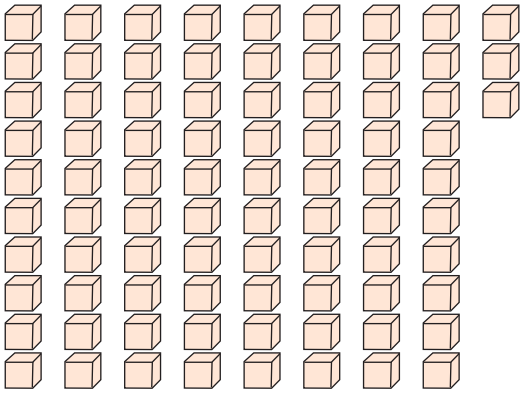

10 less than 83 is ___.

4)

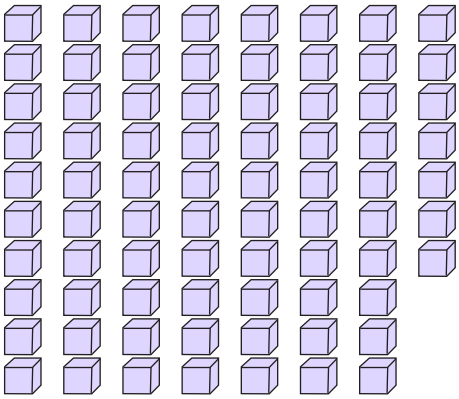

10 more than 77 is ___.

5)

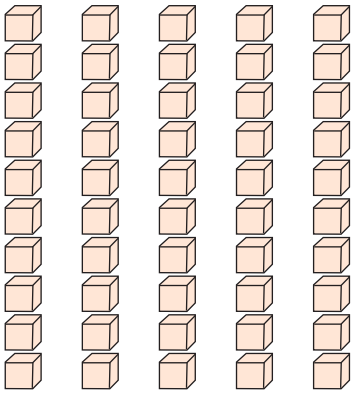

1 less than 50 is ___.

6)

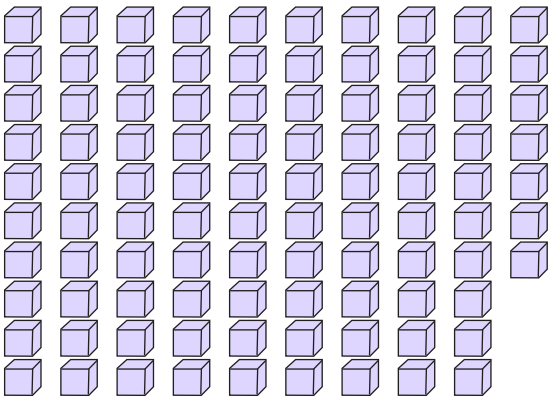

1 more than 97 is ___.

edubuzzkids.com © 2013. All Rights Reserved.